Naming Fractions

Name:

Determine which letter best describes the shaded portion.

1)

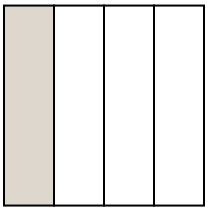

A. one-fourth
B. three-fourths
C. one-half

2)

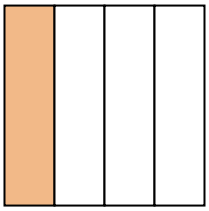

A. one-half
B. one-fourth
C. two-halves

3)

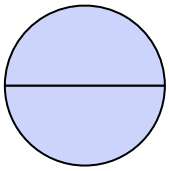

A. one-half
B. one-fourth
C. two-halves

4)

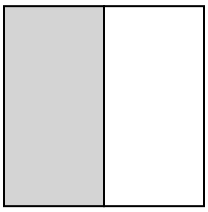

A. two-halves
B. four-fourths
C. one-half

5)

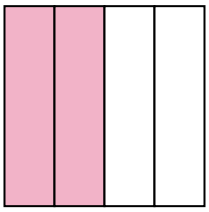

A. two-quarters
B. one-half
C. four-fourths

6)

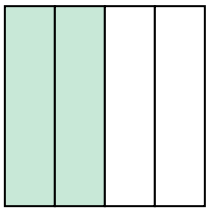

A. three-fourths
B. two-fourths
C. two-halves

7)

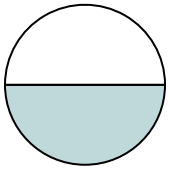

A. four-quarters
B. one-fourth
C. one-half

8)

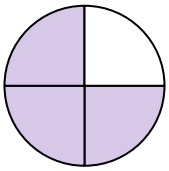

A. one-half
B. three-fourths
C. four-fourths

9)

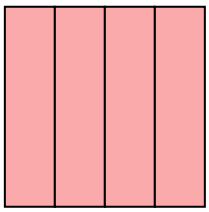

A. three-quarters
B. four-fourths
C. two-halves

Answers

1. _____
2. _____
3. _____
4. _____
5. _____
6. _____
7. _____
8. _____
9. _____

1-9	89	78	67	56	44	33	22	11	0

Naming Fractions

Name: **Answer Key**

Determine which letter best describes the shaded portion.

1)

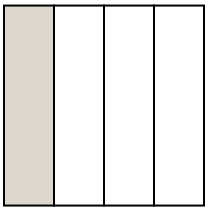

A. one-fourth
B. three-fourths
C. one-half

2)

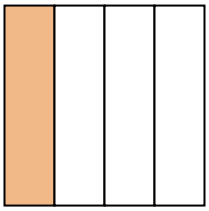

A. one-half
B. one-fourth
C. two-halves

3)

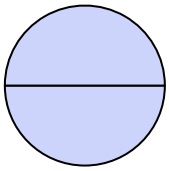

A. one-half
B. one-fourth
C. two-halves

4)

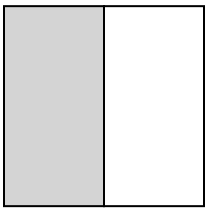

A. two-halves
B. four-fourths
C. one-half

5)

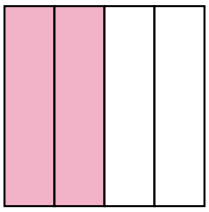

A. two-quarters
B. one-half
C. four-fourths

6)

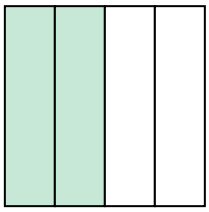

A. three-fourths
B. two-fourths
C. two-halves

7)

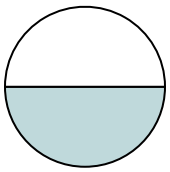

A. four-quarters
B. one-fourth
C. one-half

8)

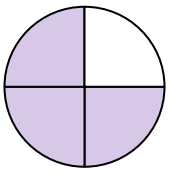

A. one-half
B. three-fourths
C. four-fourths

9)

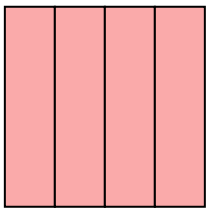

A. three-quarters
B. four-fourths
C. two-halves

Answers

1. A
2. B
3. C
4. C
5. A
6. B
7. C
8. B
9. B

1-9	89	78	67	56	44	33	22	11	0